0 - 1 - 2 - 3 - 4 - 5 - 6 - 7 - 8 - 9 - 10

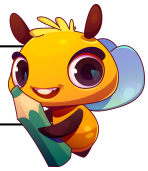

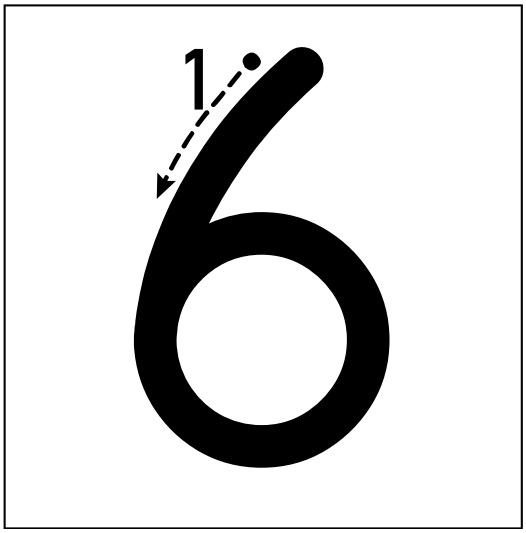

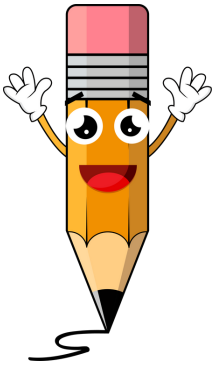

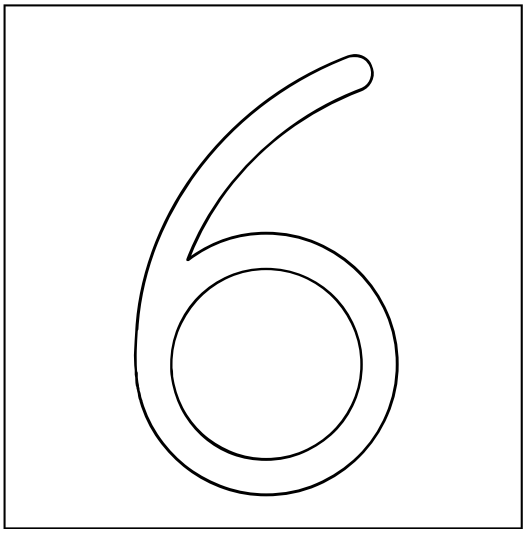

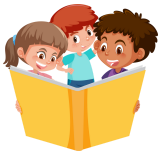

"6" Rakamındaki noktaları birleştirelim ve yazalım.

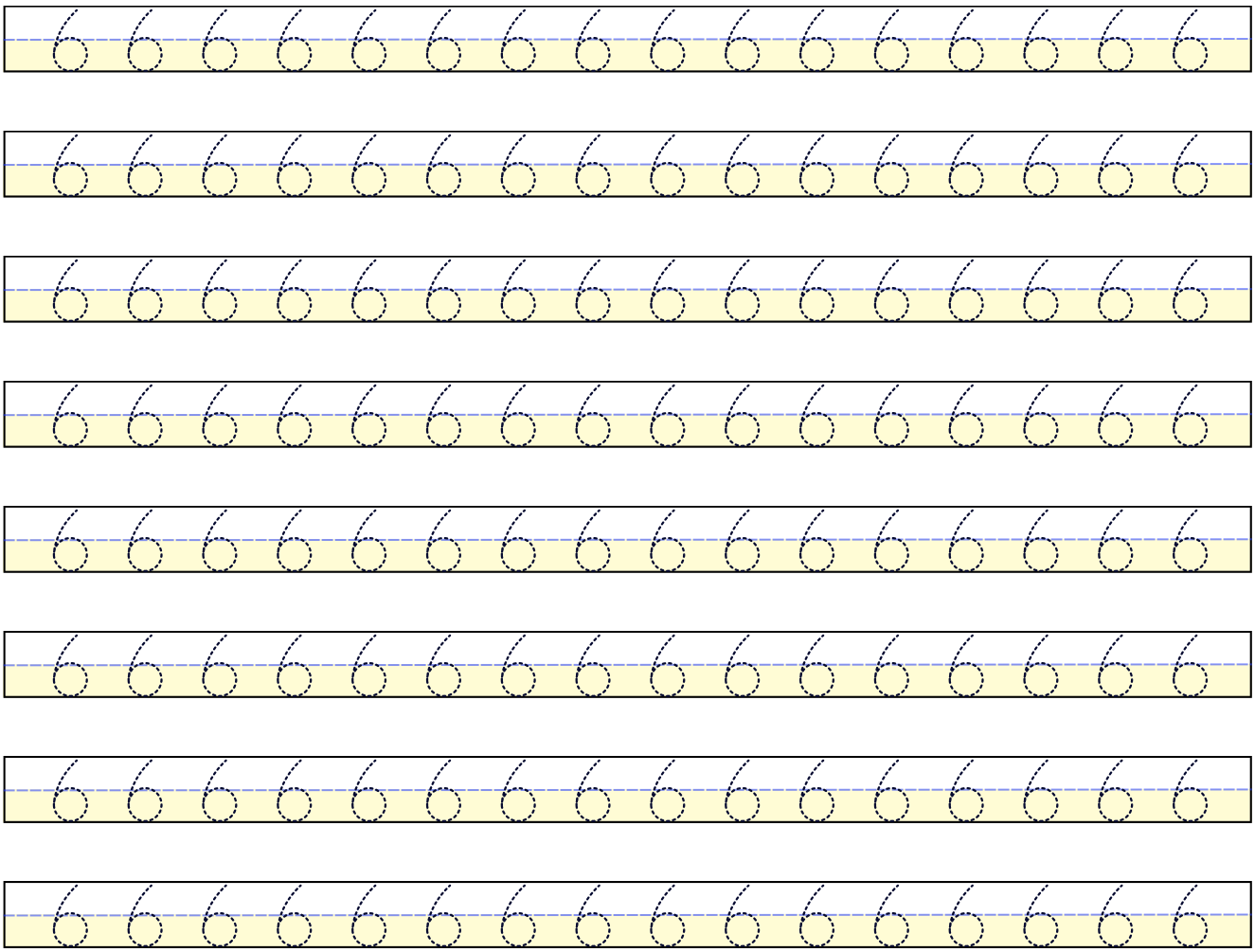

0 -

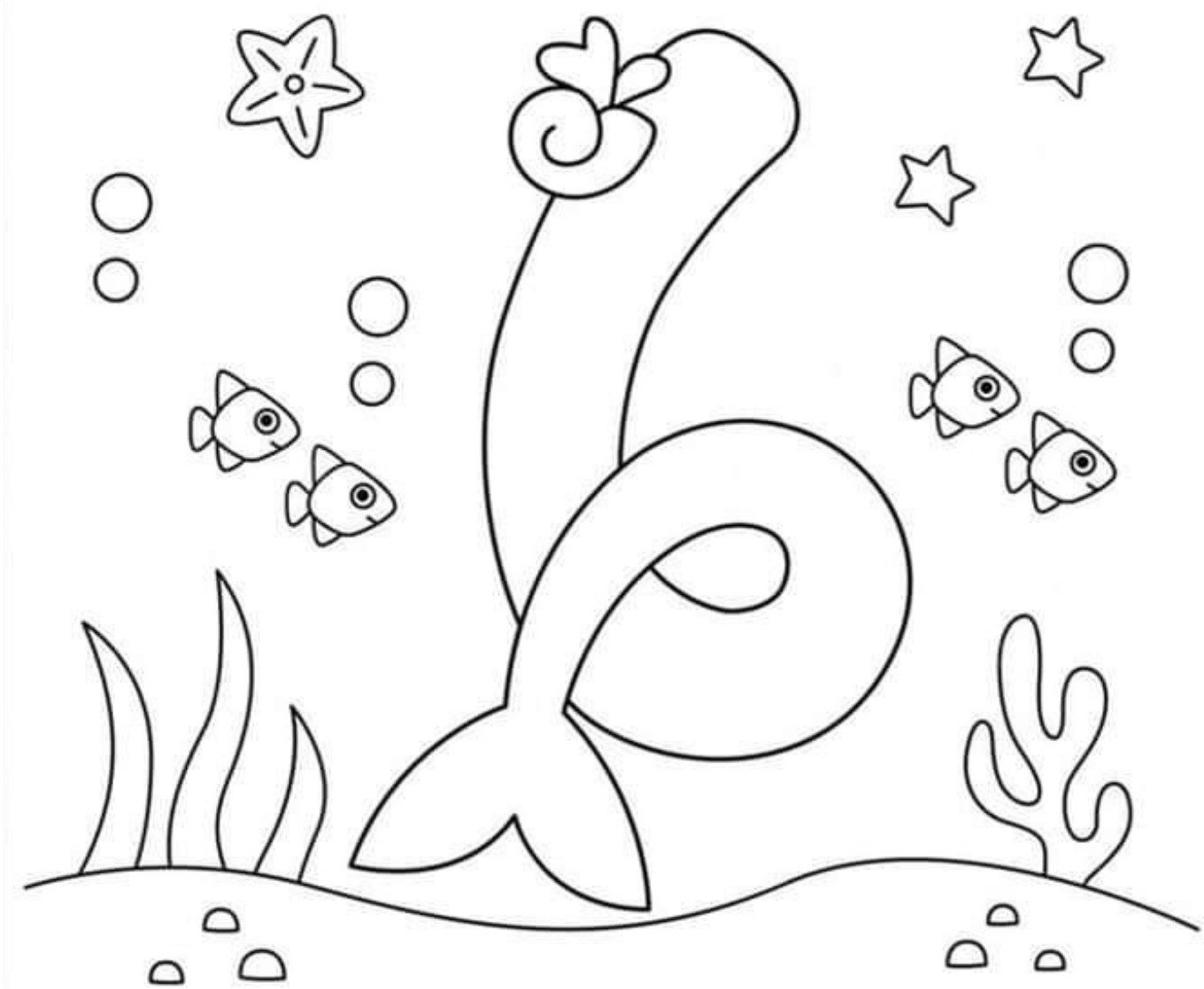

1 - 2 - 3 - 4 - 5 - 6 - 7 - 8 - 9 - 10

6 6 6 6 6 6 6 6 6 6 6 6 6 6 6 6

6 6 6 6 6 6

6 6 6 6

6 6 6

6 6