7

0 - 1 - 2 - 3 - 4 - 5 - 6 - 7 - 8 - 9 - 10

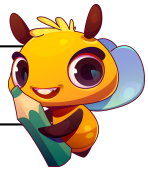

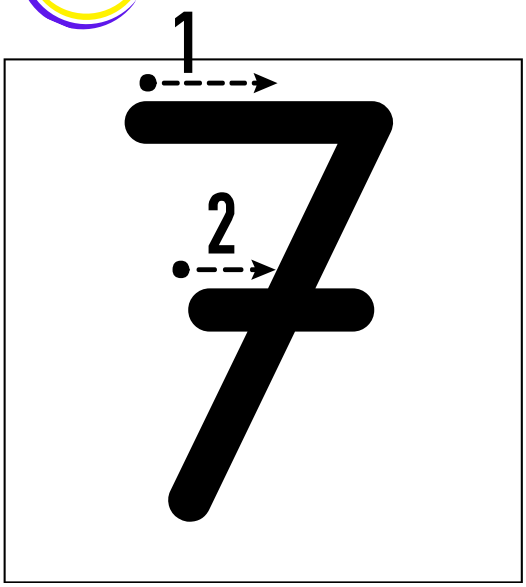

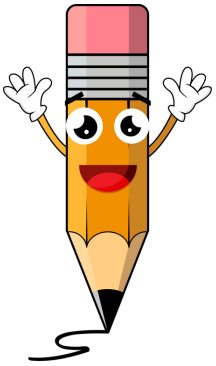

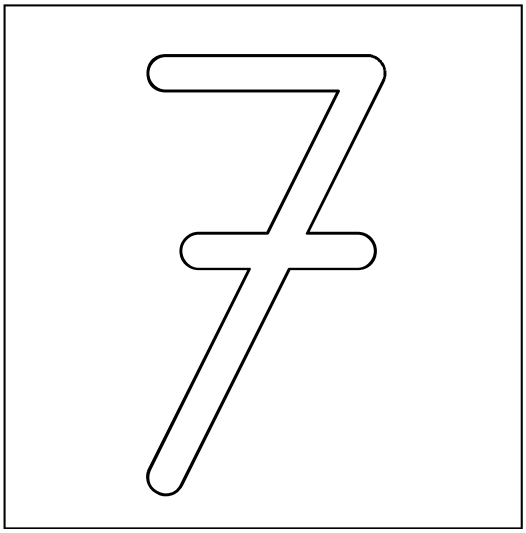

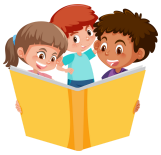

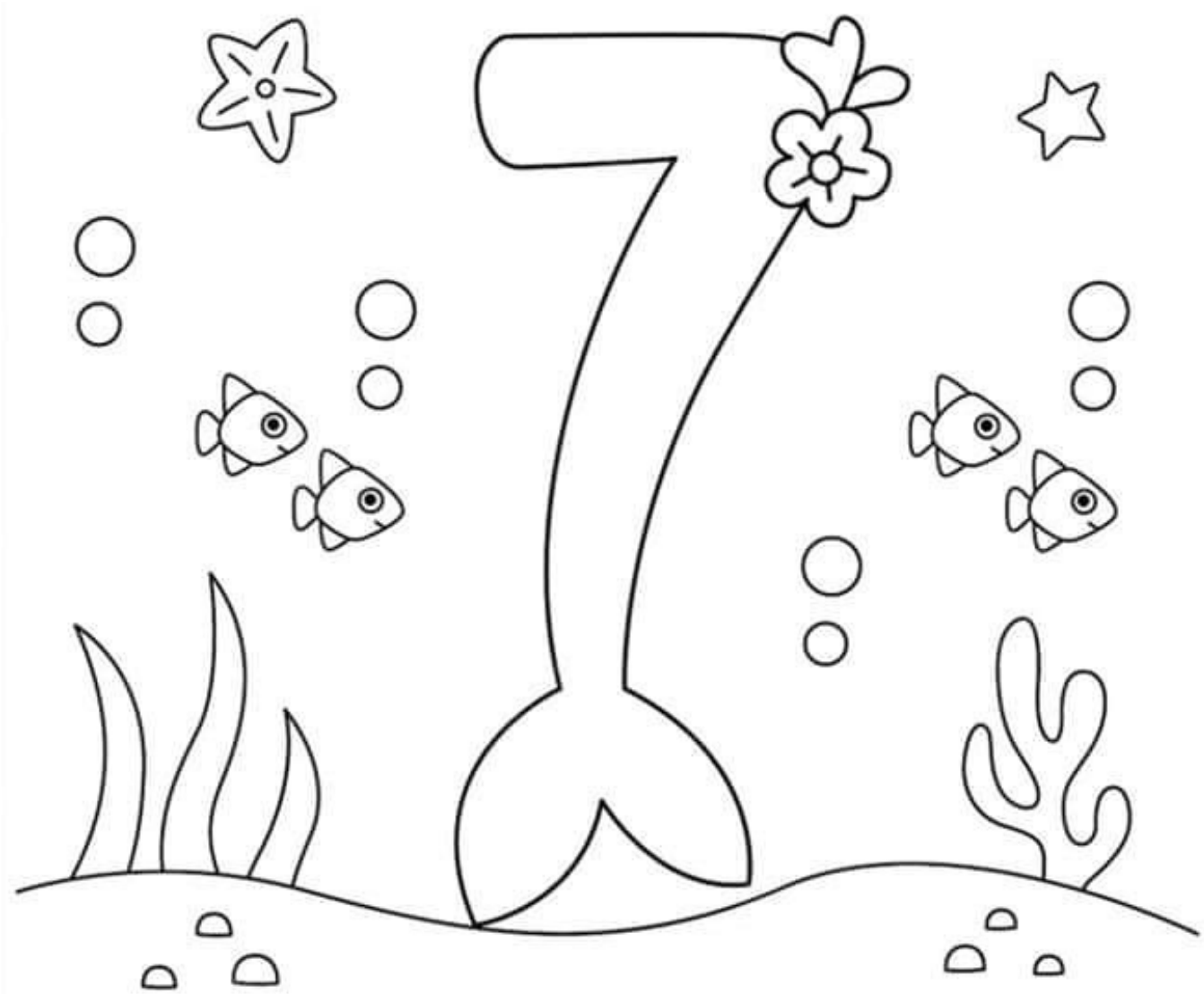

"7" Rakamındaki noktaları birleştirelim ve yazalım.

0 - 1 - 2 - 3 - 4 - 5 - 6 - 7 - 8 - 9 - 10