ADI SOYADI:	2.SINIF
MATEMATİK KONU ANLATIM ÇALIŞMASI	KONU ADI: ÖRÜNTÜ

Kutucuklardaki renkli örüntüleri boyayarak tamamlayalım.

1

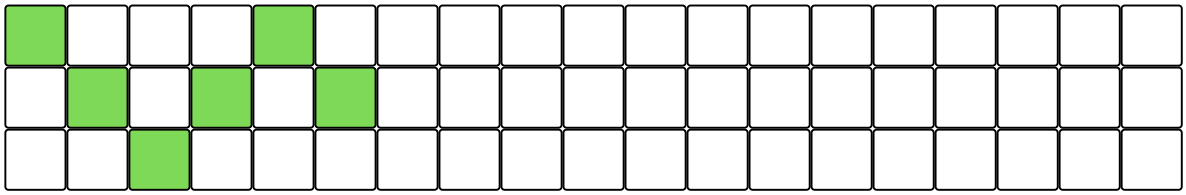

2

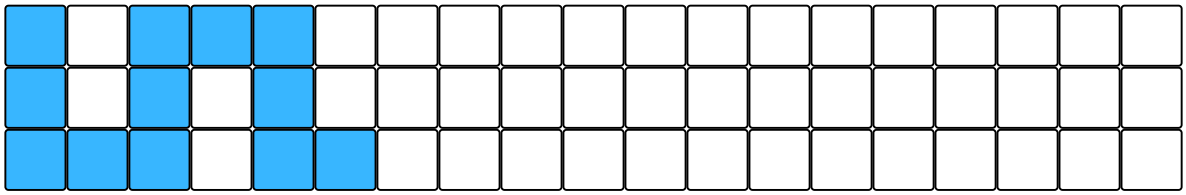

3

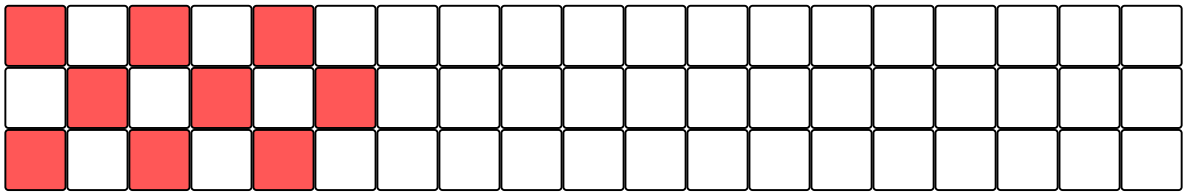

4

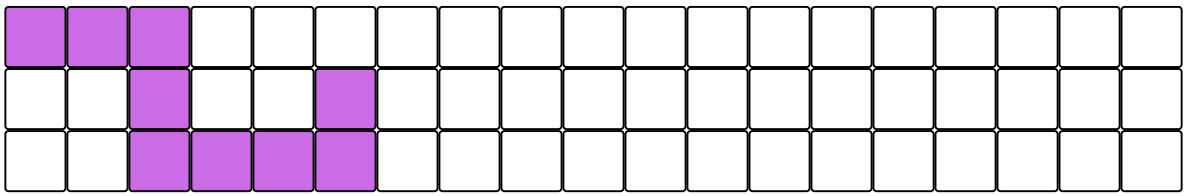

5

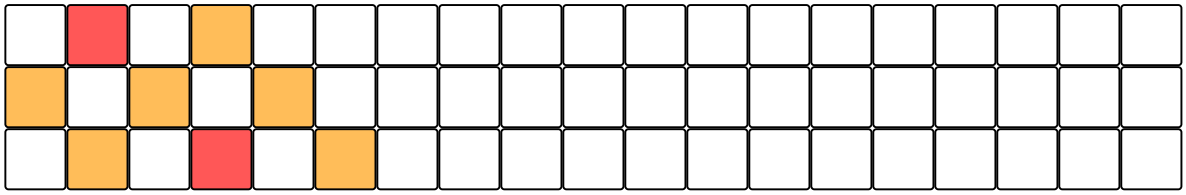

ADI SOYADI:	2.SINIF
MATEMATİK KONU ANLATIM ÇALIŞMASI	KONU ADI: ÖRÜNTÜ

Kutucuklardaki renkli örüntüleri boyayarak tamamlayalım.

1

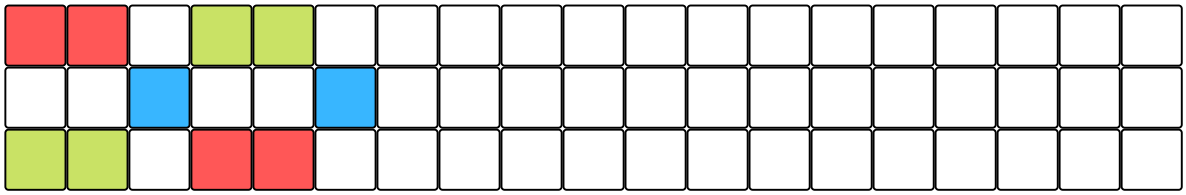

2

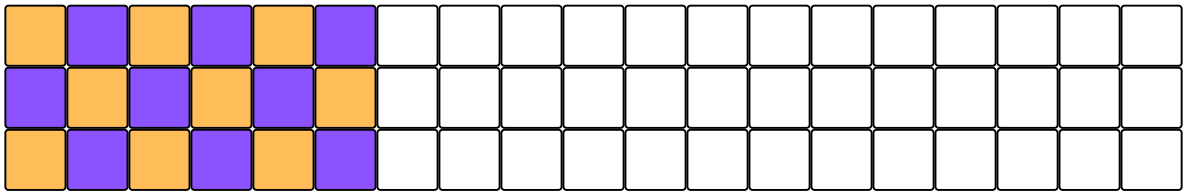

3

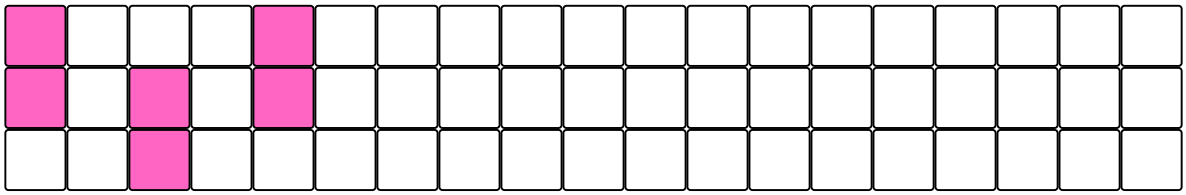

4

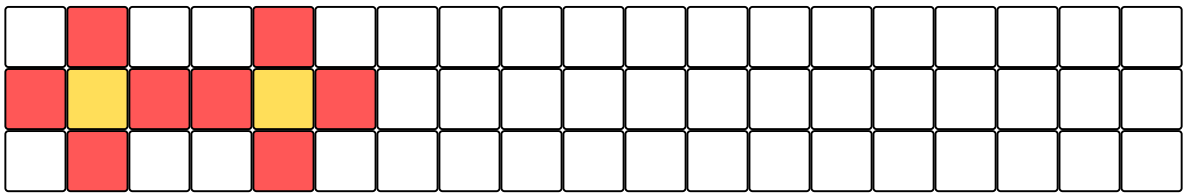

5

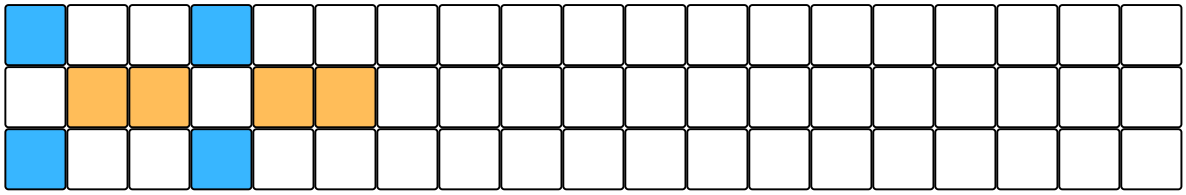

ADI SOYADI:	2.SINIF
MATEMATİK KONU ANLATIM ÇALIŞMASI	KONU ADI: ÖRÜNTÜ

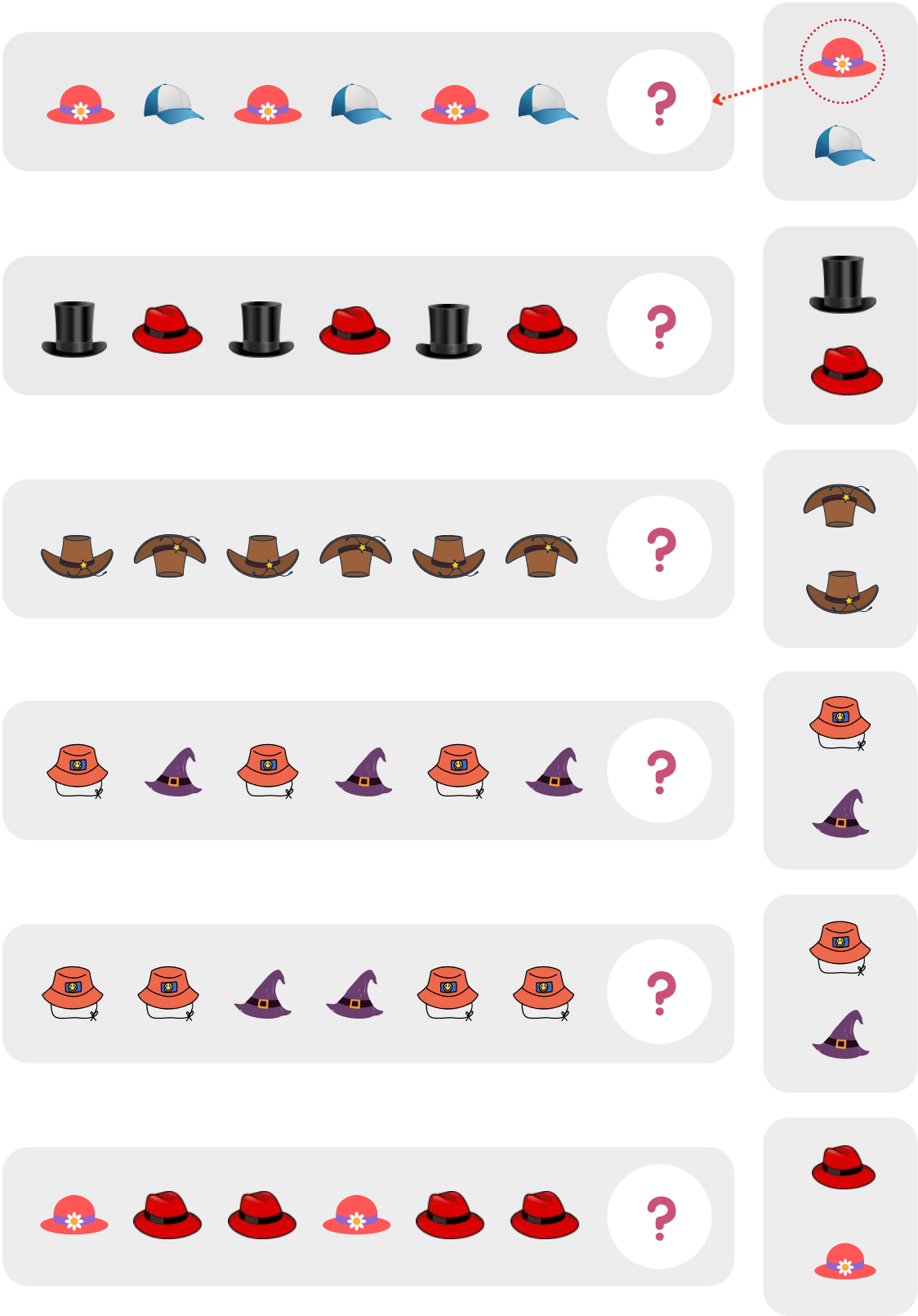

Aşağıdaki örüntüleri takip et ve soru işaretinin olduğu yere hangi şapkanın geleceğini bul.

ADI SOYADI:	2.SINIF
MATEMATİK KONU ANLATIM ÇALIŞMASI	KONU ADI: ÖRÜNTÜ

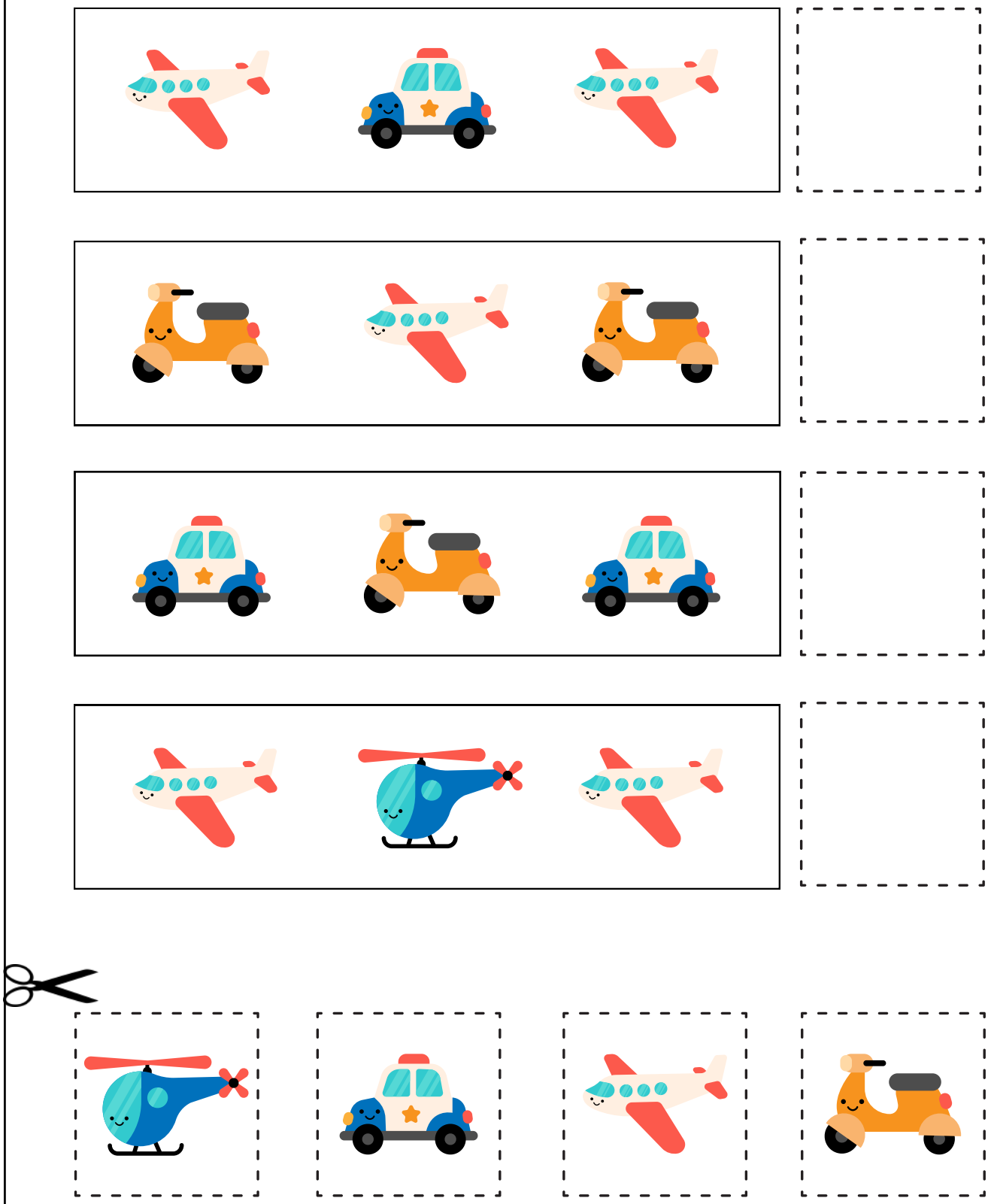

Aşağıdaki örüntüleri devam etmek için doğru resmi kesip yapıştıralım.

ADI SOYADI:	2.SINIF
MATEMATİK KONU ANLATIM ÇALIŞMASI	KONU ADI: ÖRÜNTÜ

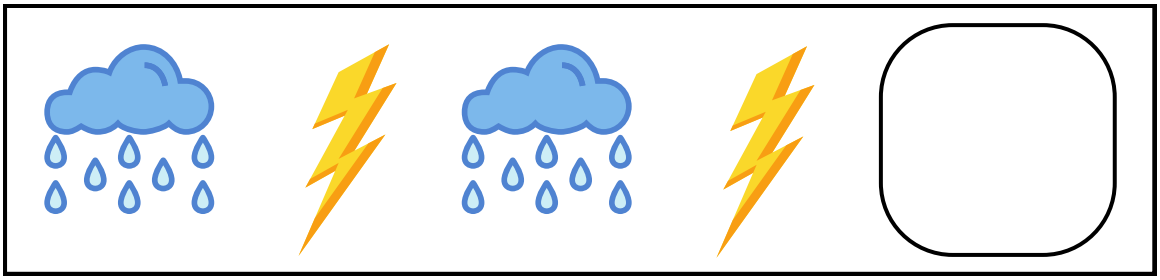

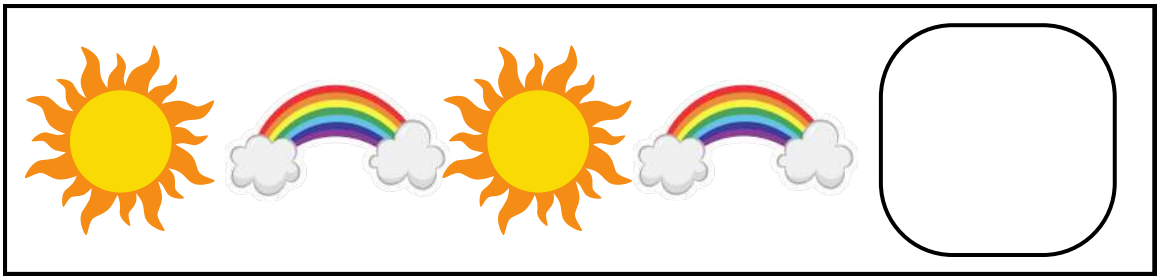

Aşağıdaki örüntüleri devam etmek için doğru resmi kesip yapıştıralım.

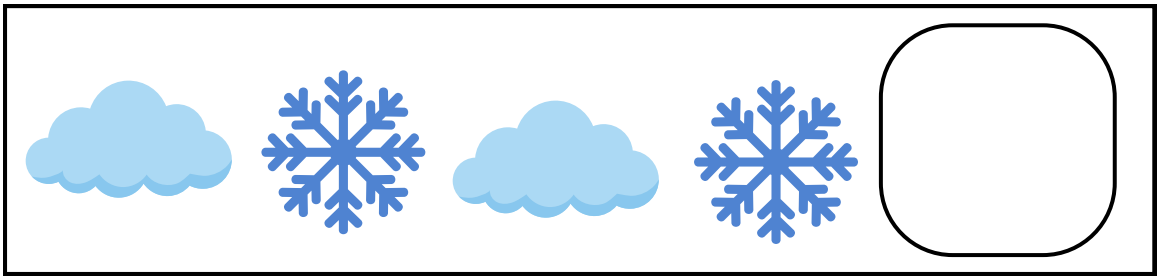

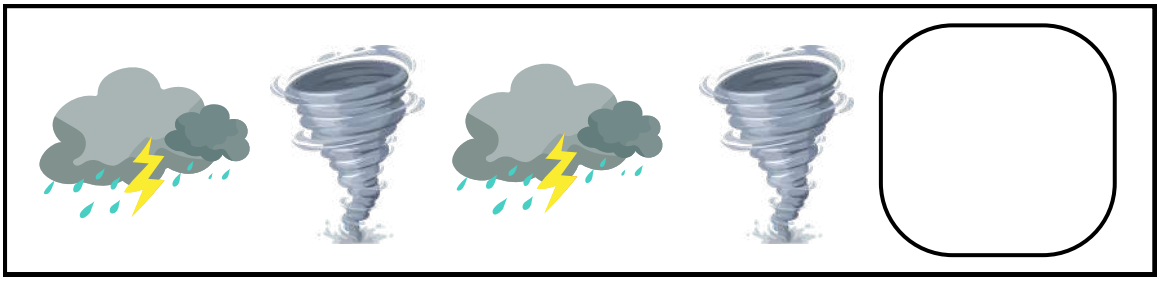

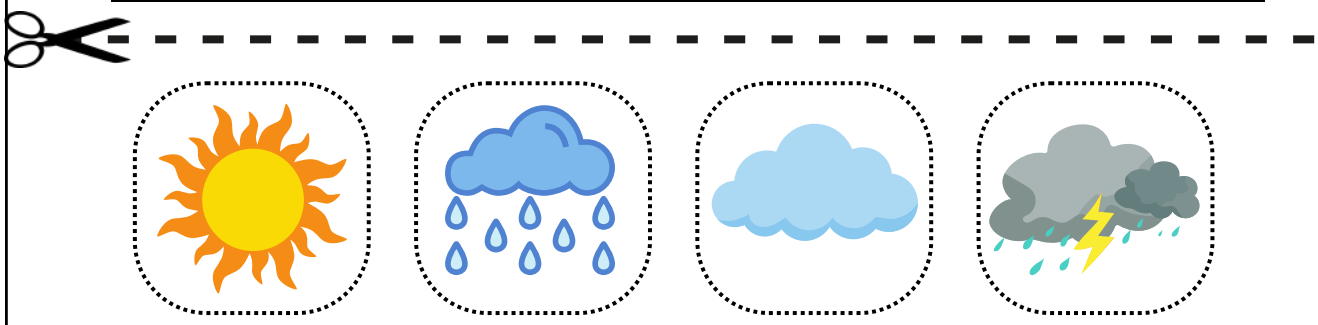

ADI SOYADI:	2.SINIF
MATEMATİK KONU ANLATIM ÇALIŞMASI	KONU ADI: ÖRÜNTÜ

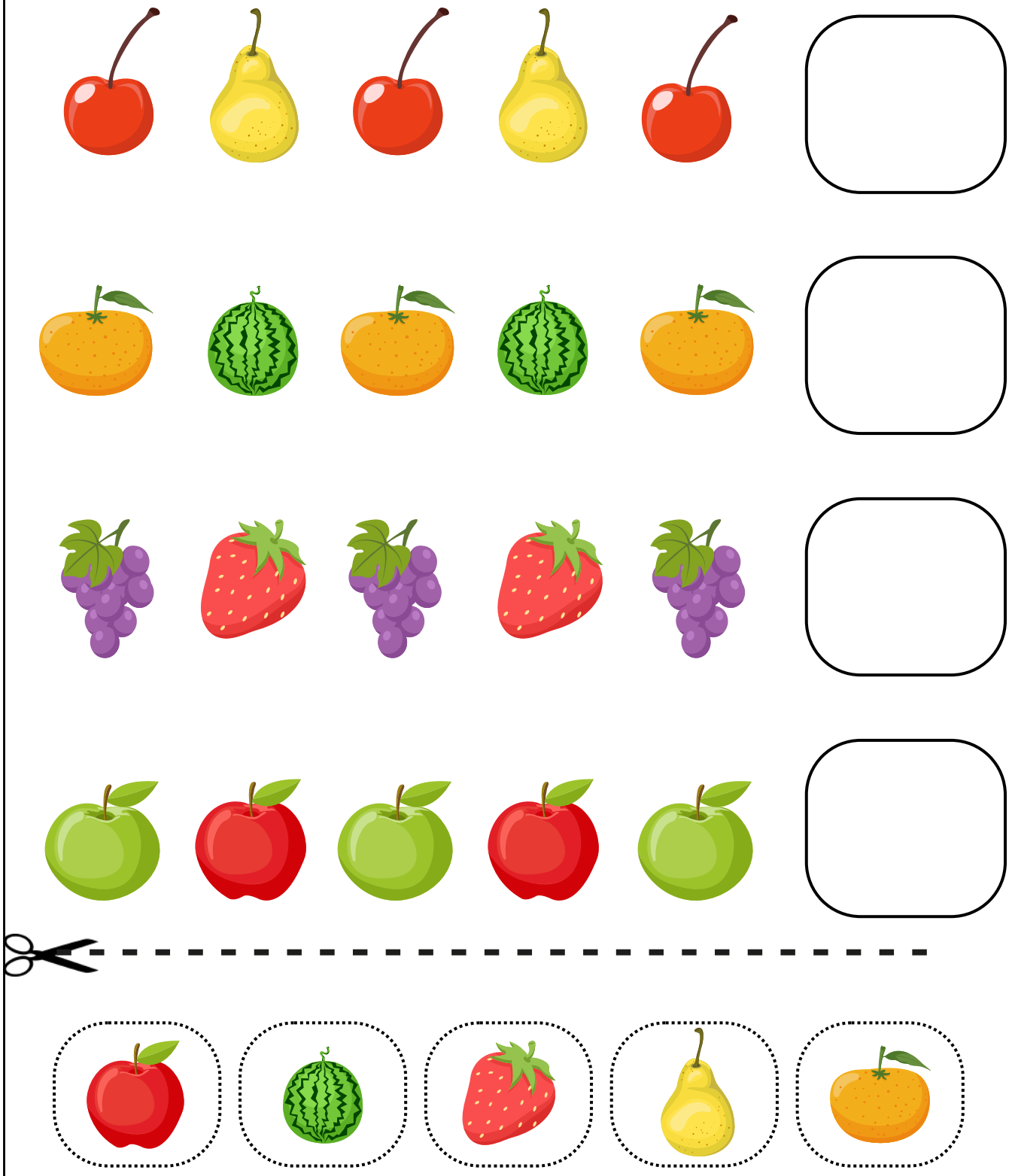

Aşağıdaki örüntüleri devam etmek için doğru resmi kesip yapıştıralım.